DAV PUBLIC SCHOOL, IFFCO, PARADEEP

SUMMER HOLIDAY HOMEWORK 2022-23

STD-I

SL. NO	SUBJECT	HOME WORK
1.	ENGLISH	**Do it in your English copy** **1) Collect words starting with the vowels a, e, i, o, u and paste.** **2) Write five lines on 'My Grand parents'.** **3) Write 10 opposite words along with the pictures.** **4) Visit to a nearby zoo and write the names of animals and birds you find there.** **5) Write in three sentences how will you help the street animals and birds in this summer? Click your own photos while taking care of it and send it.**
2.	HINDI	**1-लाल, सफ़ेद, पीले रंग से दो फूलों के चित्र चिपकाकर पहला अक्षर लिखिए।** **2-दो खट्टे और दो मीठे फलों के चित्र चिपकाकर पहला अक्षर लिखिए।** **3-आ मात्रा से दस शब्द लिखिए – जैसे** **क)दो अक्षर वाले – माता** **ख)तीन अक्षर वाले – अनार** **ग)चार अक्षर वाले – भगवान** **4- आ मात्रा से पाँच अक्षर वाले चार शब्द लिखिए – जैसे ईमानदार** **क –** **ग -** **ख-** **घ -**
3.	ODIA	୧) 'ଅ' ଠାରୁ 'ଲ' ପର୍ଯ୍ୟନ୍ତ ଅକ୍ଷରକୁ ଦୁଇଥର ଲେଖ ଓ ସେହି ଅକ୍ଷର ଗୁଡିକର ପ୍ରଥମ ଅକ୍ଷରକୁ ନେଇ ଦୁଇଟି ଶବ୍ଦ ଲେଖ । ୨) ତୁମେ ତୁମ ବାପା ଓ ମାଆଙ୍କ ସହ ଶବ୍ଦ ଖେଳ(**WORD GAME**) ଖେଳିବ ଓ ସେଥିରୁ କଣ ଶବ୍ଦ ପାଇଲ ତା'ର କାଗଜ ରେଳଗାଡି ତିଆରି କରିବ । ଯେପରି – ଗଛ, ଛକ, କତା ..... 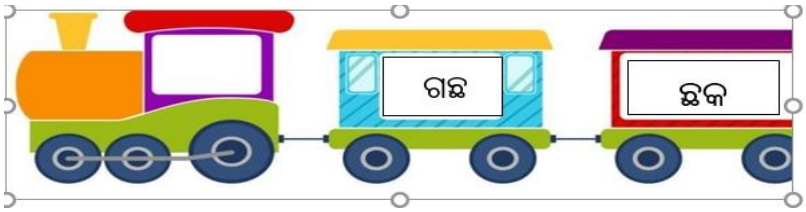 ୩) ତୁମ ଘରେ "ଆ" କାର, ଇକାର, ଈକାର ମାତ୍ରାର ଥିବା ଜିନିଷ ର ନାମ ନିଜ ଓଡିଆ ଖାତାରେ ଲେଖ ।
4.	MATHS	• **Draw or Paste pictures of different objects for different comparisons (Bigger & Smaller, Longer & Shorter, Thicker & Thinner, More & Less quantity, Smallest, Tallest, Thickest, Same size, Same height, Same quantity) in Maths Scrap book.** • **Write numbers 100 to 1 in CW copy.** • **Write Table- 1 to 5 in Table copy.** • **Do the Olympiad based worksheet.**

5.	**SCIENCE**	❖ **In your Science scrap book draw or paste:-** Fill in the boxes given below with information about yourself: 1. I am a _____. 2. My name is _____. 3. I am _____ years old. 4. I stay in _____ city. 1. The colour of my hair is _____. 2. My favourite subject is _____. 3. I like to eat _____. 4. I like to play _____. 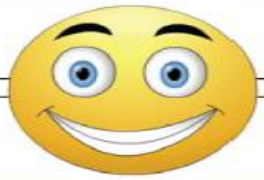 1. I study in _____ School. 2. I am in class_____. 3. My best friend's name is _____. 1. I like to _____. 2. My hobbies are _____. ➢ ➢ **Make your own *Identity card.*** ID Card Name: _____ Father's Name: _____ Mother's Name: _____ Date of birth: _____ Address: _____ Name of School: _____ Class: _____ Contact Number: _____ Blood Group: _____ Paste your photo here ➢ **2 foods from each that taste sweet, sour, salty and bitter.** ➢ **Pictures of your favourite colour, fruit, flower, dress, toy etc.** ➢ **The wrappers of the brands that keep you clean and tidy. (Soap, toothpaste, toothbrush, shampoo, hair oil).** ❖ **Keep some water in a bowl in your balcony for the thirsty birds.** ❖ **Do the Olympiad based worksheet.**
6.	**ACTIVITY**	**1. Make an album and write or paste pictures of favourite the food, colour, favourite books, favourite game and favourite flower of your family members with passport size photos (paste photo if you have).** **2. Play word game with your parents.(prepare a video of it & make an album with the words)** **3. Make a family of butterflies in a drawing sheet (like Papa butterfly, Mama butterfly and Baby butterfly) using your and your parents palm/foot and thumb.**

Request to the Parents

- **Spend minimum 1 hour with your ward daily.**
- **Allow your child to spend time with their grandparents if they are staying with you.**
- **Encourage your child to watch English news channel, National Geographic Channel and Discovery Channel every day (minimum 30 minutes).**
- **Teach your ward to use computer or laptop if available at home.**

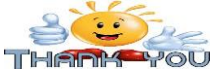

**********HAPPY HOLIDAYS**********

DAV PUBLIC SCHOOL, IFFCO, PARADEEP

HOLIDAY HOME WORK (Olympiad Based)

STD-I **SUB- SCIENCE**

ROLL:-_____ NAME:-_____

Q1. Cover your mouth while_____.

(a) Coughing b) sneezing c) yawning d) All of these

Q2. Which of these is correct?

	Do's	Don't
a)	Bite your nails.	Lick your fingers after eating
b)	Clean your ears with ear buds.	Finger in your nose.
c)	Cut nails with nail cutter.	Comb your hair daily.
d)	Cover your mouth while coughing.	Rinse your mouth with water after eating.

Q3. Which of the following statements is correct?

a) Never flush the toilet after use.

b) Keep your books here & there after use.

c) Do not take bath everyday.

d) Wipe your shoes on the foot mat before entering your house.

Q4. Sonu (5 years old) is alone in his home. He wants to eat an apple. What should he do?

a) He should use a knife to cut and eat the apple.

b) He should use a razor to cut and eat the apple.

c) He should use scissors to cut and eat the apple.

d) He should use his teeth to eat the apple.

Q5. Which of the following statement is incorrect?

a) Always bite your nails

b) Throw garbages into the dustbin.

c) Use your hanky when you cough.

d) Turn off tap after washing your hands.

Q6. Which of the folloeing is not a fruit?

a) Banana b) Apple c) Grapes d) Carrot

Q7. We eat the seeds of _____.

a) Mango b) Corn c) Banana d) Apple

Q8. Which of the following statements is Incorrect?

a) Wheat and rice are grains.

b) Dals and grams are pulses.

c) Cabbage and potatoes are vegetables.

d) Mango has many seeds.

Q9. Starting from first letter, cross out every alternate letter. Now identify the name of the animal that lives on trees.

a) DMMOJNGKRESY
b) ATTOSRFTIOSISSE
c) QSTWDAVNF
d) POTCYTIOKPVUSS

Q10. How many names of animals are hidden in the given word grid?

D	E	G	O	I	C	O	W	J
E	L	E	P	H	A	N	T	D
E	S	G	O	A	T	F	Y	O
R	A	T	X	T	Z	T	D	G

a) 7
b) 8
c) 6
d) 9

Q11. I have yellow and brown stripes on my body. I am the National animal of India. Who am I?

a) Zebra
b) Lion
c) Tiger
d) Deer

Q12. It lived by the water side,

And little did it lack,

But when we asked, "How do you do?"

It only said, "Quack-Quack".

Which animal is being referred in the above rhyme?

a) Frog
b) Duck
c) Turtle
d) Crocodile

Q13. Match the word (Column-I) that rhymes with your body part (Column-II) and select the correct option.

Column-I	Column-II
A) Band	1) Chin
B) Thin	2) Nose
C) Close	3) Neck
D) Check	4) Hand

a) A-2, B-4, C-1, D-3
b) A-4, B-1, C-2, D-3
c) A-4, B-2, C-3, D-1
d) A-1, B-4, C-3, D-2

Q14. Rohit: Mom, it seems you have lit incense stick (Agarbatti) in the house.

Which body part Rohit most likely used to know about the incense stick?

a) Hands
b) Nose
c) Tongue
d) Ears

Q15. Complete the following sentences by choosing the correct sequence of words.

We need _____ to cover our body.

We need a _____ to live in.

_____ helps us to grow and stay healthy.

a) Plant, House, Exercise.
b) Clothes, Food, House
c) Clothes, House, Food
d) Clothes, Bike, Milk

Q16. Match the columns & select the correct option.

Column-I	Column-II
A) Drinking impure water	1. Makes the air dirty.
B) While brushing teeth	2. Makes the water dirty.
C) Smoke from the vehicles	3. Turn off the tap.
D) Washing clothes by the river side	4. Can make us sick.

a) A-4, B-3, C-1, D-2 c) A-2, B-1, C-4, D-3

b) A-1, B-2, C-3, D-4 d) A-4, B-3, C-2, D-1

Q17. Match the columns and select the correct option.

Column-I	Column-II
A) Summer days are	1. Cold.
B) Winter days are	2. A windy day.
C) A strong wind blows on	3. Rainy.
D) Monsoon days are	4. Hot.

a) A-4, B-1, C-2, D-3 c) A-2, B-1, C-4, D-3

b) A-1, B-2, C-3, D-4 d) A-4, B-3, C-2, D-1

Q18. Which of the following statements is Incorrect?

a) Drink a lot of water in summer.

b) Take an umbrella while going out in the rain.

c) Go out to play on a windy day.

d) Wear woolen clothes in winter.

Q19. Complete the following paragraph by selecting the correct sequence of words.

The earth goes around the _____. In winter there is a _____ on mountains. Children make _____ and play with snow.

a) Moon, Rainfall, Puddles. c) Sun, Snowfall, Snowmen

b) Sun, Rainfall, kite d) Moon, Fire, Snowmen

Q20. Select the Incorrect pair.

a) Hot day - Gumboots

b) Rainy day - Umbrella

c) Cold day - Bonfire

d) Sunny day - Sunglasses

**********HAPPY HOLIDAYS**********

DAV PUBLIC SCHOOL, IFFCO, PARADEEP

HOLIDAY HOME WORK (Olympiad Based)

STD-I **SUB- MATHS**

ROLL:-_____ NAME:-_____

Q1. Which kite correctly matches with 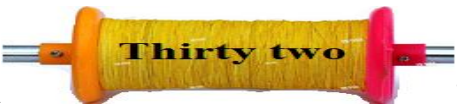

?

a) 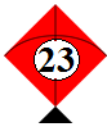

b) 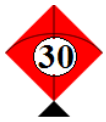

c) 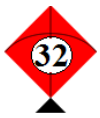

d) 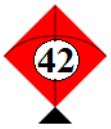

Q2. Rohan had 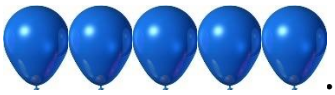 **. Out of them** 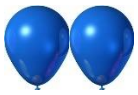 **burst. Which number sentence represents how many balloons left?**

a) 5 - 2 **b) 4 - 0** **c) 3 + 2** **d) 5 + 2**

Q3. Total number of flowers shown below are _____.

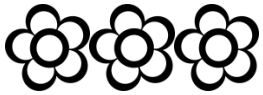

Red flowers

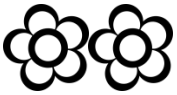

Yellow flowers

a) 3 + 3= 6 **b) 3 + 2=5** **c) 3 – 2= 1** **d) 4 + 1= 5**

Q4. What comes after 17 and before 25?

a) 16 **b) 25** **c) 17** **d) 20**

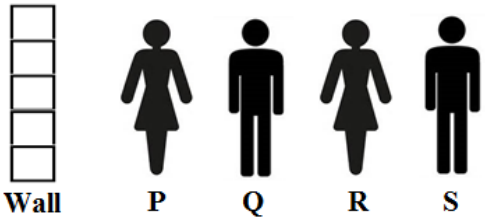

Q5. Who is most far away from the wall?

a) S **b) Q** **c) R** **d) P**

Q6.

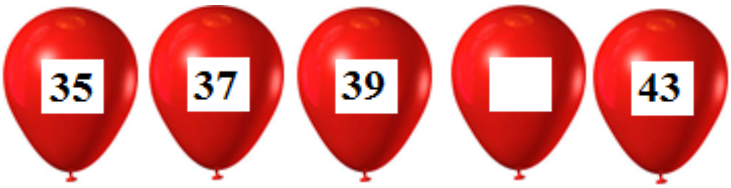

What is the mising number?

a) 40 **b) 41** **c) 42** **d) 44**

Q7. Which number is 1 less than 23?

a) Twenty three **b) Twenty four** **c) Twenty two** **d) Twenty one**

Q8.

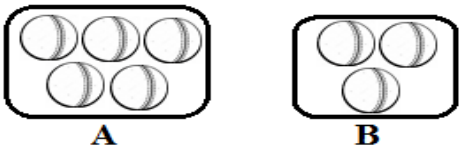

How many more balls are there in box A than in box B?

a) 2 b) 1 c) 3 d) 4

Q9. Which of the following object can roll?

a) 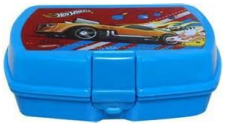 b) 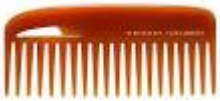 c) 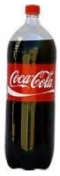 d) 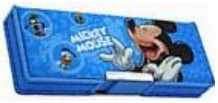

Q10. Which of the following object can slide?

a) 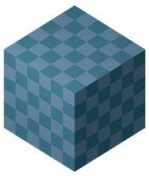 b) 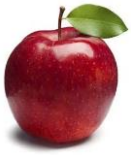 c) 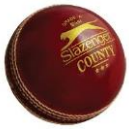 d) 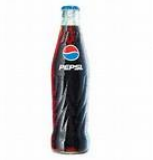

Q11.Which abacus shows 1 more than 31?

a) 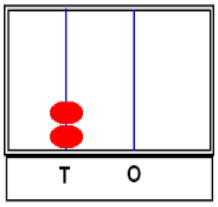

b) 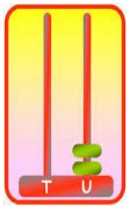

c) 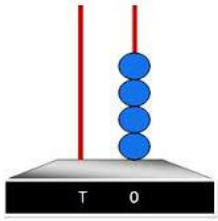

d) 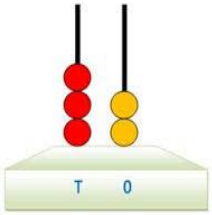

Q12. Rohan counts 5 more than 3. Which of the following is Rohan's number?

a) 3 + 5 b) 5 - 3 c) 3 + 3 d) 5 + 5

Q13.

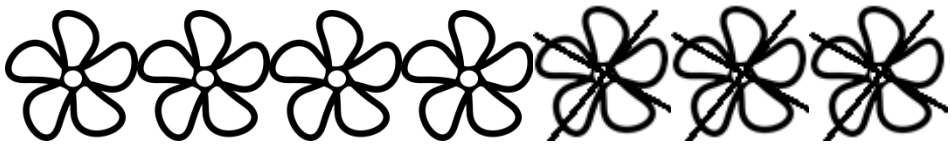

Look at the picture. It shows _____.

a) 7 – 2= 5 b) 5 +2=7 c) 4 + 3=7 d) 7 – 3= 4

Q14. Rima has 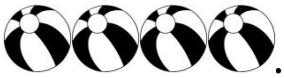 . **Tina has** 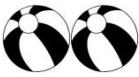 . **How many balls are there?**

a) 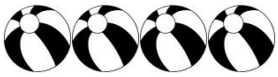

b) 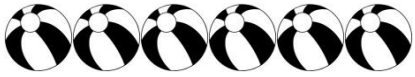

c) 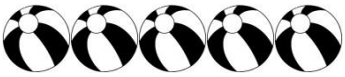

d) 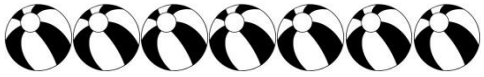

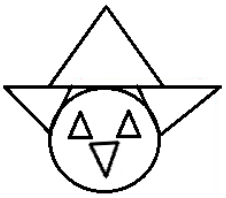

Q15. How many triangles are there in this picture?

a) 5 b) 7 c) 6 d) 3

Q16. I want to eat the biggest apple. Which apple wii I eat?

a) 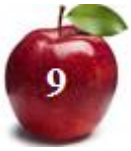

b) 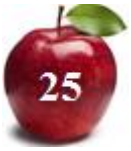

c) 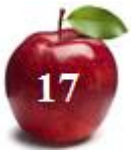

d) 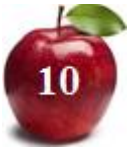

Q17. What is the expanded form of 47?

a) 4 Tens + 7 Ones c) 7 Tens + 4 Ones

b) 40 Tens + 7 Ones d) 70 Tens + 4 Ones

Q18. Which number is less than 15?

a) 2 Tens + 5 Ones c) 1 Tens + 9 Ones

b) 1 Tens + 7 Ones d) 1 Tens + 1 Ones

Q19. Which pencil is the thickest?

a) 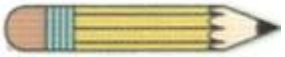

c) 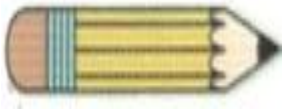

b) 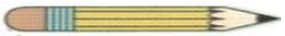

d) 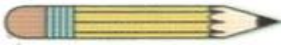

Q20. Month June comes after _____.

a) July b) April c) August d) May

**********HAPPY HOLIDAYS**********